Math Nums Ops Algebra and Geometry 7_6

Student Name:_____ Date:_____

1.

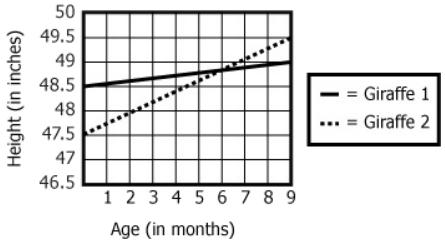

Giraffe Height

At which age is Giraffe 2 taller than Giraffe 1?

A. 1 month

B. 8 months

C. 4 months

2.

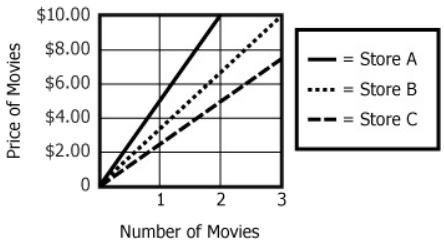

Movie Rental Costs

Which store has the cheapest movies?

A. A

B. B

C. C

3.

Horses That Can Be on a Ranch

Horses	Acres
2	50
4	100
6	150

How many horses can be on a 200 acre ranch?

A. 12

B. 8

C. 7

4.

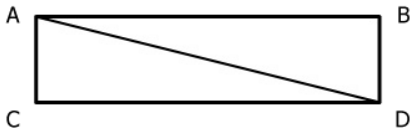

Triangle ACD is congruent to Triangle DBA

AB =

A. AC

B. CD

C. AD

5.

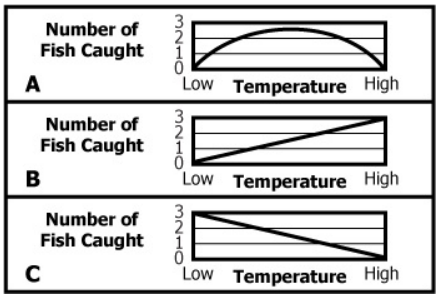

Which shows that the number of fish caught goes **down** as temperature goes **up**?

A. A

B. B

C. C

6.

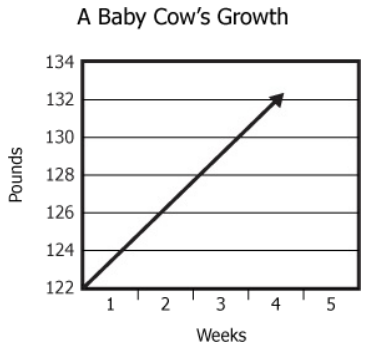

About how many pounds does the baby cow gain each week?

A. 3

B. 10

C. 116

7.

16 ounces = 1 pound

Jason has 32 ounces of salt.

How many pounds is this?

A. 2

B. 48

C. 16

8.

Dart Game

Wins	Prizes
2	1
4	2
6	3

How many wins do you need for each prize?

A. 3

B. 2

C. 1

9.

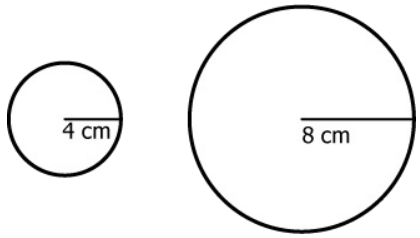

The circles are ___ .

A. not similar or congruent

B. congruent

C. similar

10.

Part Name	Toy Size	Real Car Size
Car	3″	120″
Door Handle	?	5″

A toy car is a scale model of a real car.

? = ___

A. 15"

B. 0.125"

C. 8"

11.

1 pound = 16 ounces

Frank has $2\frac{1}{2}$ pounds of apples.

How many ounces of apples does he have?

A. 2.8

B. 40

C. 32

12.

Weight of Baby Seals

Seal Number	Age (months)	Weight (pounds)
1	1	5
	2	10
	3	15
	4	20
2	1	10
	2	12.5
	3	15
	4	17.5

How much will Seal 2 weigh at 6 months?

A. 20.5 pounds

B. 22.5 pounds

C. 15 pounds

13.

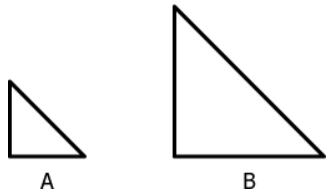

The side lengths of Triangles A and B have a ratio of 1 : 2.

Triangles A and B have equal angles.

They are ___.

A. not congruent or similar

B. similar

C. congruent

14.

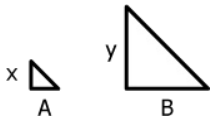

Triangles A and B are similar.

$$\frac{x}{y} = \frac{1}{3}$$

$$\frac{x}{y} = \frac{3}{?}$$

? = ___

A. 9

B. 12

C. 6

15.

There are 400 tickets to a show.

Half cost $20 and half cost $30.

How much do all the tickets cost?

A. $10,000

B. $8,000

C. $12,000

16.

8 out of 10 doctors use floss.

There are 40 doctors.

How many use floss?

A. 32

B. 30

C. 22

© 2013 University of Oregon