**Math Geometry Measurement and Algebra 5_8**

Student Name:_____ Date:_____

**1.**

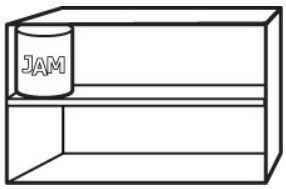


How many jams fit in the box?

**A.** 30

**B.** 8

**C.** 5

**2.**

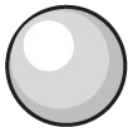

What is this?

**A.** sphere

**B.** cube

**C.** prism

**3.**

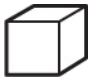
= 7

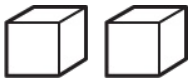
= ___

**A.** 11

**B.** 9

**C.** 14

**4.**

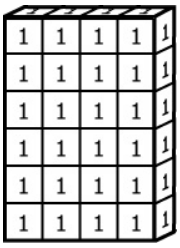


Volume = ___ units$^3$

**A.** 10

**B.** 16

**C.** 24

**5.**

*About* how many 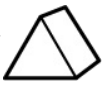

fit in 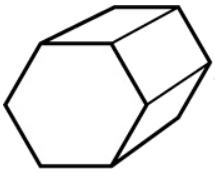 ?

**A.** 36

**B.** 18

**C.** 6

**6.**

How many 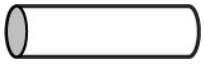 fit in

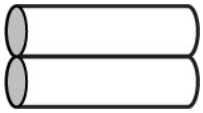 ?

**A.** 2

**B.** 0

**C.** 1

**7.**

1 cube 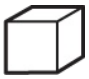 = 1 unit$^3$

A big box has 6 rows of 3 cubes.

Volume = ___ units$^3$

**A.** 18

**B.** 24

**C.** 12

**8.**

A box is 5 × 3 × 7 cm.

Volume = ___ cm$^3$

**A.** 537

**B.** 105

**C.** 222

**9.**

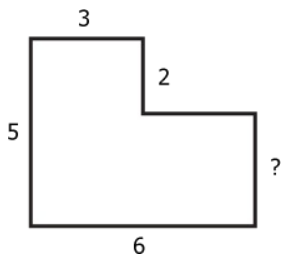


? = ___

**A.** 5

**B.** 3

**C.** 6

**10.**

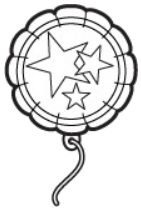

The amount of air in a balloon

is its ___.

**A.** height

**B.** volume

**C.** distance

**11.**

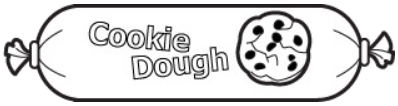


This cookie dough is 20 oz.

3 friends split it evenly.

*About* how much does each get?

**A.** 10 oz.

**B.** 5 oz.

**C.** 7 oz.

**12.**

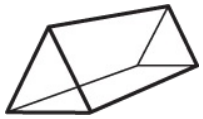

How many triangle bases on this prism?

**A.** 4

**B.** 3

**C.** 2

**13.**

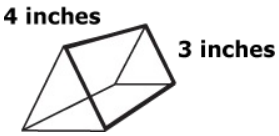


Area of black rectangle = ___ $in^2$

**A.** 8

**B.** 10

**C.** 12

**14.**

Which tells how much sugar a cup can hold?

**A.** volume

**B.** area

**C.** height

**15.**

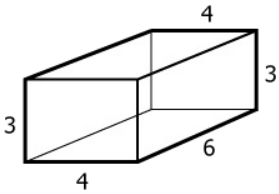


Surface area = ___

**A.** 2(3 × 4) + 2(4 × 6) + 2(3 × 6)

**B.** 3 + 4 + 4 + 6

**C.** 2(3 + 4) × 2(4 + 6) × 2(3 + 6)

**16.**

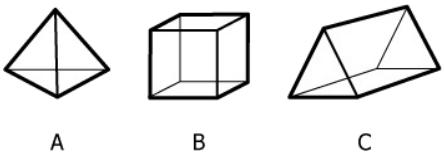


Which has the most angles?

**A.** A

**B.** B

**C.** C

© 2013 University of Oregon