Math Measurement 4_3

Student Name:_____ Date:_____

1.

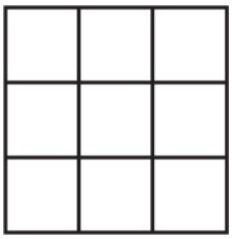

How many squares?

A. 6

B. 9

C. 4

2.

How many 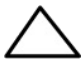 fit in 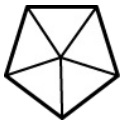 ?

A. 3

B. 5

C. 4

3.

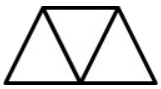

How many triangles?

A. 1

B. 3

C. 5

4.

How many 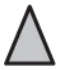 fit in

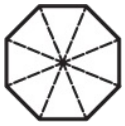 ?

A. 6

B. 8

C. 7

5.

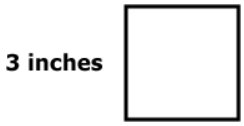

This is a square.

Area = ___ in^2

A. 6

B. 12

C. 9

6.

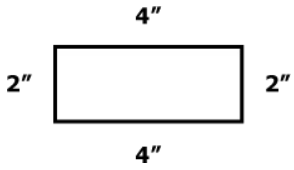

Perimeter = ___

A. 12"

B. 4"

C. 2"

7.

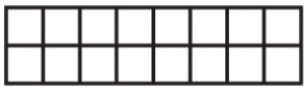

Which shows the area?

A. 8 + 2 = 10

B. 2 × 8 = 16

C. 8 × 8 = 64

8.

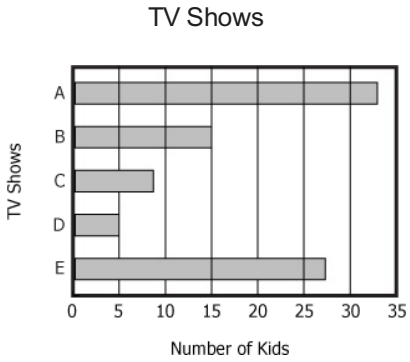

About how many kids watch D and E?

A. 25

B. 5

C. 32

9.

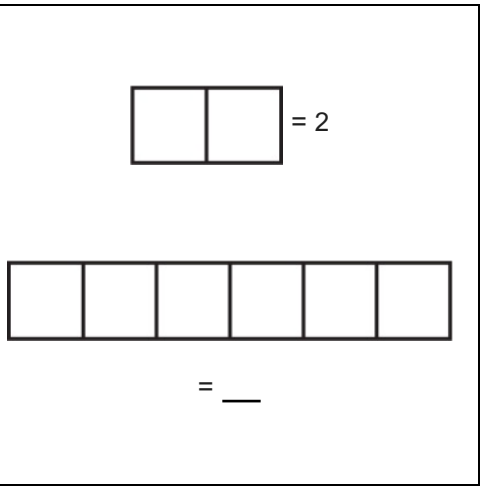

A. 6

B. 4

C. 8

10.

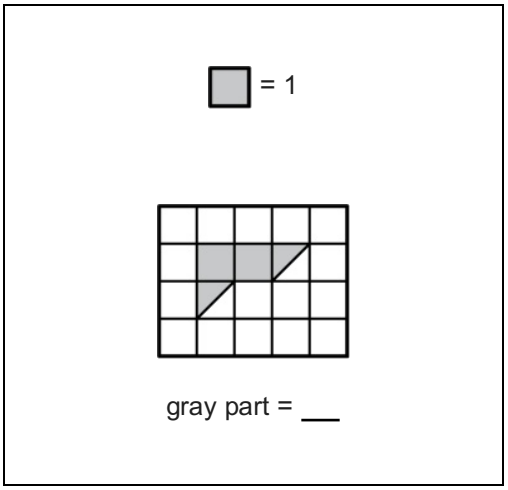

A. 4

B. 3

C. 5

11.

Which is the length around a square?

A. perimeter

B. volume

C. area

12.

The amount of space

in an octagon = ___

A. length

B. width

C. area

13.

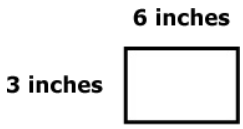

Area = ___ in^2

A. 9

B. 24

C. 18

14.

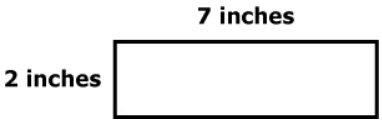

Area = ___ in^2

A. 14

B. 20

C. 18

15.

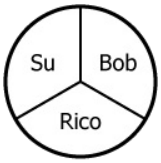

Tickets

There are 30 tickets in all.

Everyone sells the same amount.

How many tickets do Bob and Rico sell?

A. 20

B. 15

C. 30

16.

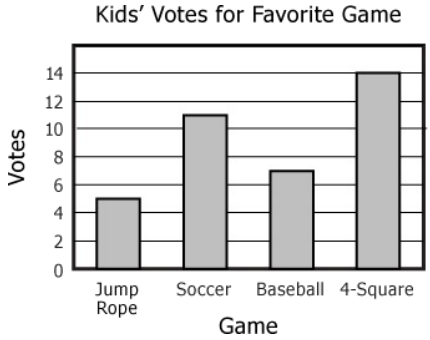

Which game has the fewest votes?

A. Jump Rope

B. Soccer

C. Basketball

© 2013 University of Oregon