Math Numbers and Operations 4_3

Student Name:_____ Date:_____

1.

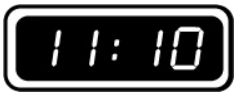

What time will it be in 20 minutes?

A. 12:00

B. 11:00

C. 11:30

2.

quarter 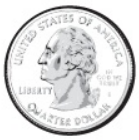 = $0.25

How many quarters are in $1?

A. 4

B. 5

C. 3

3.

Batting Averages

Name	Average
Lefty Louis	.236
Slugger Sue	.309
Billy Bunter	.217
Henry Homer	.368

Who has the lowest average?

A. Lefty Louis

B. Billy Bunter

C. Slugger Sue

4.

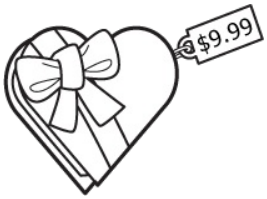

Tia pays $10.00.

She gets ___ back.

A. $0.01

B. $1.00

C. $0.25

5.

$\frac{1}{2}$ = ___

A. 0.25

B. 0.5

C. 0.2

6.

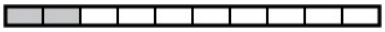

How many tenths are gray?

A. 2

B. 4

C. 3

7.

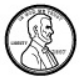 penny	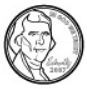 nickel	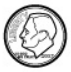 dime
0.01	0.05	0.10
$\frac{1}{100}$	?	$\frac{10}{100}$

? = ___

A. $\frac{50}{100}$

B. $\frac{50}{50}$

C. $\frac{5}{100}$

8.

School Carnival Games	
Ring Toss	10¢
Fish Pond	20¢
Penny Toss	15¢
Grab Bag	50¢

Brandi has $2.00.

She spends it all on the Ring Toss.

How many times does she play?

A. 12

B. 10

C. 20

9.

21.1 > ___

A. 14.5

B. 22.9

C. 32.4

10.

Batting Averages

Name	Average
Lefty Louis	.236
Slugger Sue	.309
Billy Bunter	.217
Henry Homer	.368

Whose average is almost .4?

A. Slugger Sue

B. Henry Homer

C. Lefty Louis

11.

___ > 0.8

A. 1

B. 0.5

C. 0

12.

Bill buys a book for $1.25.

He pays with $5.00.

He gets ___ back.

A. $3.25

B. $4.25

C. $3.75

13.

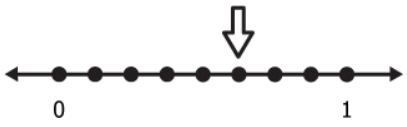

Which is here?

A. $\frac{5}{8}$

B. $\frac{1}{2}$

C. $\frac{3}{4}$

14.

1.0 =

A. $\frac{1}{2} + \frac{1}{3} + \frac{1}{2} + \frac{1}{3}$

B. $\frac{1}{3} + \frac{1}{4} + \frac{1}{3} + \frac{1}{4}$

C. $\frac{1}{4} + \frac{1}{4} + \frac{1}{4} + \frac{1}{4}$

15.

1.0 =

A. $\frac{2}{3} + \frac{1}{3}$

B. $\frac{1}{4} + \frac{1}{4}$

C. $\frac{1}{3} + \frac{1}{3}$

16.

0.4 < ___

A. 0.2

B. 0.5

C. 0

© 2013 University of Oregon