Math Numbers and Operations 4_2

Student Name:_____ Date:_____

1.

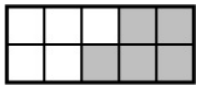

gray part = ___

A. 0.5

B. 1.0

C. 10

2.

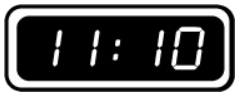

Pat starts work now in 30 minutes.

What time does she start work?

A. 11:00

B. 12:00

C. 11:40

3.

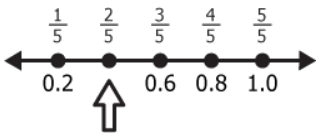

Which is here?

A. 0.4

B. 0.2

C. 0.6

4.

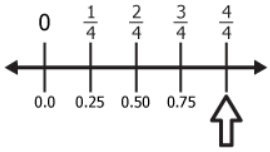

Which is here?

A. 1.00

B. 0.75

C. 1.75

5.

0.333 is *about* ___

A. $\frac{1}{3}$

B. $\frac{1}{333}$

C. $\frac{1}{4}$

6.

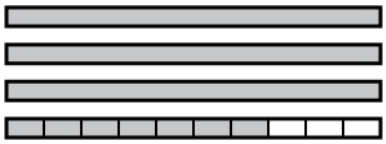

What amount is gray?

A. 3.25

B. 3.00

C. 3.70

7.

1.5 =___

A. 1

B. $1\frac{1}{2}$

C. 2

8.

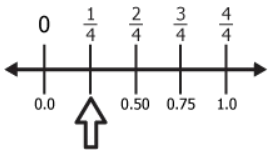

Which is here?

A. 0.25

B. 0.75

C. 0.33

9.

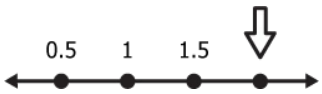

Which is here?

A. 2.0

B. 2.5

C. 1.8

10.

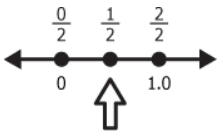

Which is here?

A. 0.5

B. 0.0

C. 1.0

11.

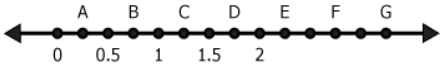

Where is 1.25?

A. A

B. B

C. C

12.

School Carnival Games	
Ring Toss	10¢
Fish Pond	20¢
Penny Toss	15¢
Grab Bag	50¢

Tara buys 3 Grab Bags.

She plays Fish Pond 2 times.

About how much does she spend?

A. $1.50

B. $3.00

C. $2.00

13.

Helen gets $1.25 a day.

She gets $5.00 in ___ days.

A. 4

B. 3

C. 5

14.

21.0200 =

A. 21.02

B. 21.00

C. 210.2

15.

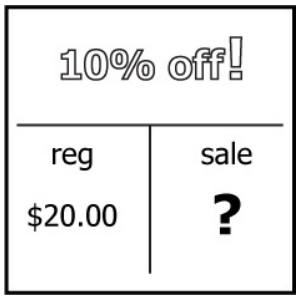

? = ___

A. $18.00

B. $15.00

C. $16.50

16.

Jim has $7.05.

Sam gives him $2.25.

How much does he have now?

A. $9.75

B. $9.30

C. $8.25

© 2013 University of Oregon