Math Numbers Operations and Algebra 2_3

Student Name:_____ Date:_____

1.

$$\begin{array}{r} 8 \\ +\ 9 \\ \hline \end{array}$$

A. 16

B. 17

C. 18

2.

$$\begin{array}{r} 10 \\ -\ \ 5 \\ \hline \end{array}$$

A. 6

B. 4

C. 5

3.

$$\begin{array}{r} 7 \\ +\ 8 \\ \hline \end{array}$$

A. 14

B. 15

C. 16

4.

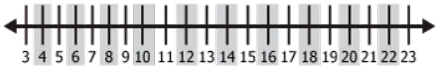

Start at 7. Move forward 4.

Where are you now?

A. 11

B. 10

C. 12

5.

Phil has 95 airplanes.
He gives 21 away.

About how many does he have left?

A. 65

B. 75

C. 70

6.

Bill has 22 grapes. Jane has 20 grapes.

About how many grapes in all?

A. 30

B. 50

C. 40

7.

$$\begin{array}{r} 3 \\ 8 \\ +\,8 \\ \hline \end{array}$$

A. 19

B. 20

C. 18

8.

Rick has 5 balloons. Rose has 4 balloons.

About how many balloons in all?

A. 10

B. 6

C. 12

9.

$$\begin{array}{r} 9 \\ -\ 1 \\ \hline \end{array}$$

A. 8

B. 9

C. 7

10.

$$\begin{array}{r} 12 \\ -\ \ 8 \\ \hline \end{array}$$

A. 3

B. 5

C. 4

11.

You have 7 dimes and 1 nickel. How much money do you have?

A. $0.70

B. $0.75

C. $0.65

12.

$$\begin{array}{r} 831 \\ -\ 109 \\ \hline \end{array}$$

A. 712

B. 722

C. 732

13.

$$\begin{array}{r} 604 \\ +\,359 \\ \hline \end{array}$$

A. 963

B. 973

C. 953

14.

$$\begin{array}{r} 584 \\ -\;\;42 \\ \hline \end{array}$$

A. 552

B. 532

C. 542

15.

Dan has 75 raisins.
He gives 28 away.

About how many does he have left?

A. 55

B. 50

C. 45

16.

$$\begin{array}{r} 14 \\ -\;\;7 \\ \hline \end{array}$$

A. 8

B. 7

C. 6

© 2013 University of Oregon