Math Numbers Operations and Algebra 2_1

Student Name:_____ Date:_____

1.

$$\begin{array}{r} 5 \\ 5 \\ +\ 6 \\ \hline \end{array}$$

A. 17

B. 16

C. 15

2.

$$\begin{array}{r} 6 \\ +\ 6 \\ \hline \end{array}$$

A. 12

B. 13

C. 11

3.

$$\begin{array}{r} 761 \\ +\ 135 \\ \hline \end{array}$$

A. 896

B. 886

C. 906

4.

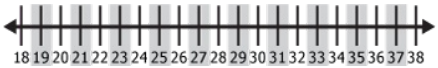

Start at 20. Move forward 11.

Where are you now?

A. 32

B. 31

C. 30

5.

Karen saw 40 pigs. Wendy saw 36 pigs.

About how many pigs in all?

A. 75

B. 70

C. 80

6.

$$\begin{array}{r} 19 \\ -\ 17 \\ \hline \end{array}$$

A. 2

B. 3

C. 1

7.

$$\begin{array}{r} 935 \\ -\ 221 \\ \hline \end{array}$$

A. 714

B. 704

C. 724

8.

$$\begin{array}{r} 11 \\ -\ \ 7 \\ \hline \end{array}$$

A. 3

B. 4

C. 5

9.

You have 1 quarter and 2 pennies. How much money do you have?

A. $0.32

B. $0.27

C. $0.22

10.

You have 1 half dollar, 1 dime, and 1 penny. How much money do you have?

A. $0.56

B. $0.54

C. $0.61

11.

You have 1 half dollar, and 13 pennies. How much money do you have?

A. $0.69

B. $0.71

C. $0.63

12.

You have 1 half dollar and 7 nickels, and 2 pennies. How much money do you have?

A. $0.87

B. $0.77

C. $0.68

13.

$$\begin{array}{r} 772 \\ -\ 107 \\ \hline \end{array}$$

A. 665

B. 655

C. 675

14.

Rick saw 20 birds. Sue saw 23 birds.

About how many birds in all?

A. 50

B. 45

C. 30

15.

Rudy saw 22 crows. Beth saw 24 crows.

About how many crows in all?

A. 45

B. 50

C. 35

16.

$$\begin{array}{r} 15 \\ -\ \ 8 \\ \hline \end{array}$$

A. 6

B. 7

C. 8

© 2013 University of Oregon