Math Measurement 2_8

Student Name:_____ Date:_____

1.

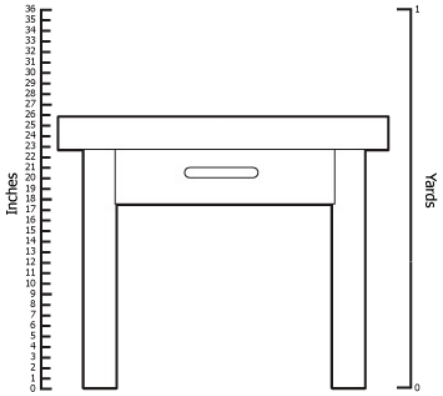

How tall is the desk?

A. 30 in

B. .5 yd

C. 26 in

2.

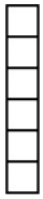

How many units high?

A. 6

B. 7

C. 5

3.

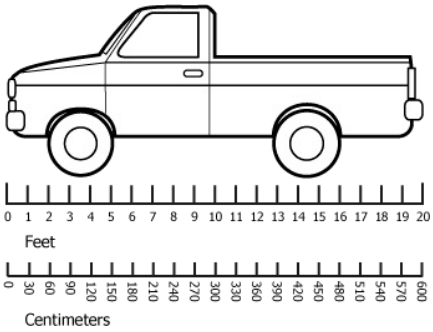

How long is the truck?

A. 16 ft

B. 500 cm

C. 20 ft

4.

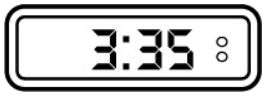

Which clock shows this time?

A. 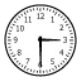

B. 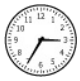

C. 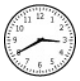

5.

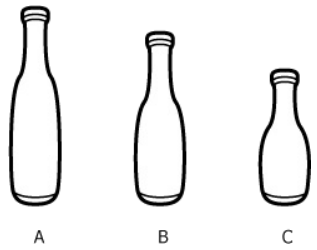

A ___ C

A. <

B. >

C. =

6.

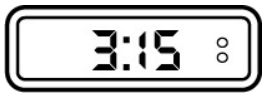

Which clock shows this time?

A. 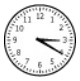

B. 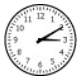

C. 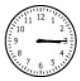

7.

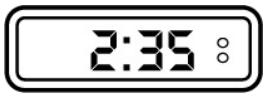

Which clock shows this time?

A. 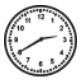

B. 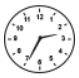

C. 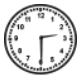

8.

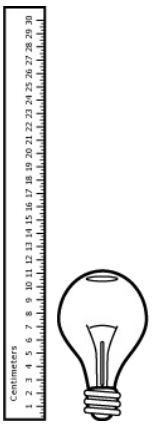

About how tall is the light bulb?

A. 11 cm

B. 12 cm

C. 10 cm

9.

To measure how big a marble is you would use:

A. feet

B. inches

C. meters

10.

65 seconds ___ 1 minute

A. <

B. =

C. >

11.

2 days ___ 48 hours

A. =

B. <

C. >

12.

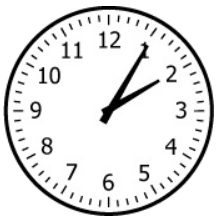

What time does the clock show?

A. 2:10

B. 2:05

C. 1:10

13.

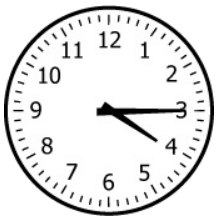

What time does the clock show?

A. 4:20

B. 4:15

C. 4:10

14.

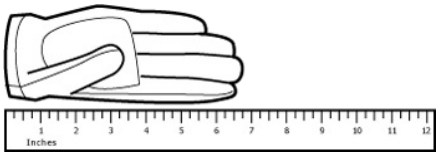

About how long is the glove?

A. 7 in

B. 8 in

C. 6 in

15.

13 months ___ 1 year

A. <

B. >

C. =

16.

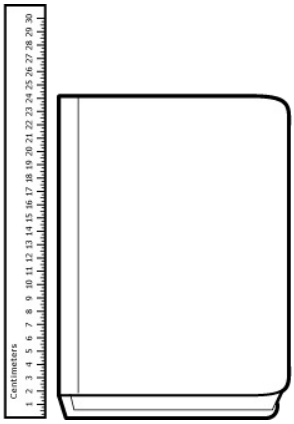

About how tall is the book?

A. 25 cm

B. 23 cm

C. 24 cm

© 2013 University of Oregon