Math Measurement 2_7

Student Name:_____ Date:_____

1.

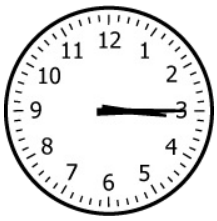

What time does the clock show?

A. 3:10

B. 3:20

C. 3:15

2.

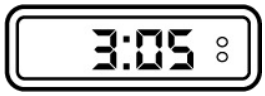

Which clock shows this time?

A. 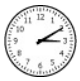

B. 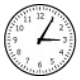

C. 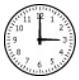

3.

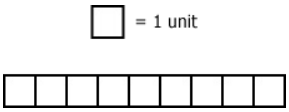

How many units long?

A. 11

B. 10

C. 9

4.

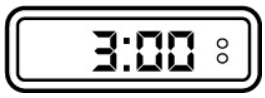

Which clock shows this time?

A. 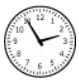

B. 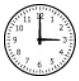

C. 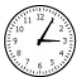

5.

27 days, 1 month, 24 hours

Which is longest?

A. 27 days

B. 1 month

C. 24 hours

6.

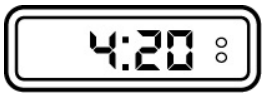

Which clock shows this time?

A. 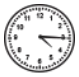

B. 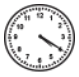

C. 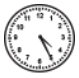

7.

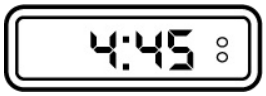

Which clock shows this time?

A. 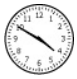

B. 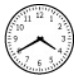

C. 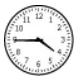

8.

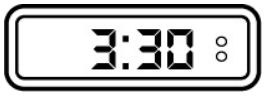

Which clock shows this time?

A. 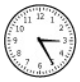

B. 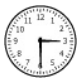

C. 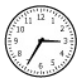

9.

To measure how big an onion is you would use:

A. centimeters

B. meters

C. feet

10.

2 weeks ___ 13 days

A. <

B. >

C. =

11.

To measure how tall a desk is you would use:

A. meters

B. inches

C. kilometers

12.

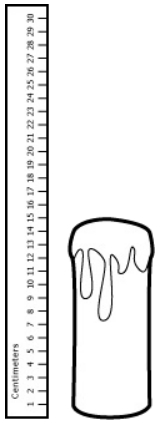

How tall is the candle?

A. 16 cm

B. 15 cm

C. 14 cm

13.

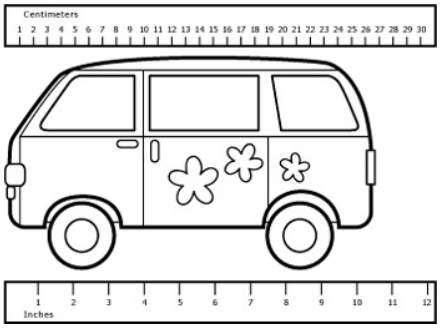

How long is the toy car?

A. 9 in

B. 27 cm

C. 29 cm

14.

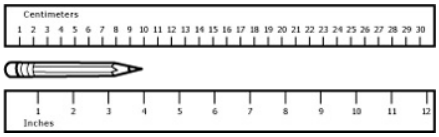

How long is the pencil?

A. 9 cm

B. 5 in

C. 4 in

15.

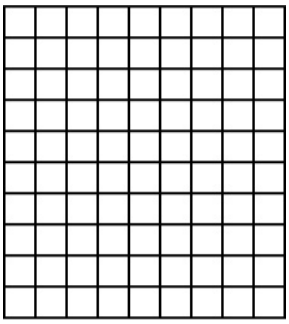

How many units wide?

A. 8

B. 9

C. 10

16.

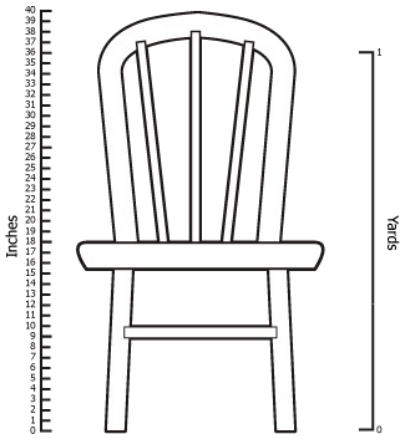

How tall is the chair?

A. 40 in

B. 30 in

C. 1 yd

© 2013 University of Oregon