Math Numbers and Operations 2_9

Student Name:_____ Date:_____

1.

306

How many in the hundreds place?

A. 6

B. 0

C. 3

2.

69, 70, 71, 72, ___

What goes here?

A. 74

B. 73

C. 75

3.

935, 210, 872

Which is greatest?

A. 210

B. 872

C. 935

4.

584, 859, 445

Which is greatest?

A. 584

B. 445

C. 859

5.

What number has
1 hundreds + 15 tens + 17 ones?

A. 167

B. 157

C. 267

6.

357

How many in the tens place?

A. 5

B. 7

C. 3

7.

64, 491, 323

Which is greatest?

A. 323

B. 64

C. 491

8.

190, 203, 418

Which is greatest?

A. 190

B. 203

C. 418

9.

61, 66, 71, 76, ___

What goes here?

A. 86

B. 91

C. 81

10.

What number has
4 tens + 35 ones?

A. 45

B. 75

C. 43

11.

365

What number is in the ones place?

A. 6

B. 5

C. 3

12.

63, 68, 73, 78, ___

What goes here?

A. 88

B. 93

C. 83

13.

What number has
17 tens + 17 ones?

A. 171

B. 177

C. 187

14.

What number has
7 tens + 21 ones?

A. 91

B. 721

C. 72

15.

What number has
4 tens + 13 ones?

A. 43

B. 53

C. 413

16.

What number has 17 ones?

A. 10

B. 12

C. 17

© 2013 University of Oregon