Math Geometry 1_6

Student Name:_____ Date:_____

1.

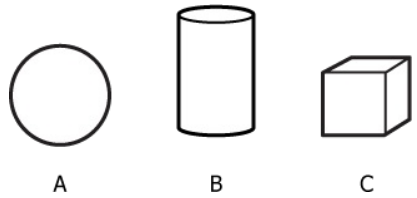

Which shape is a cube?

A. A

B. B

C. C

2.

Which are different?

A. 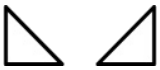

B. 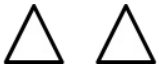

C. 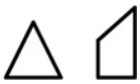

3.

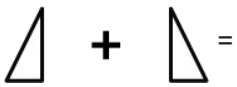

A. 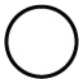

B. 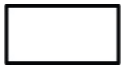

C. 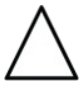

4.

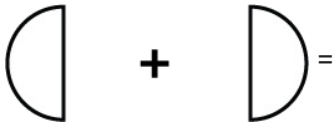

A. 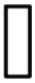

B. 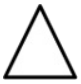

C. 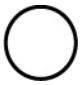

5.

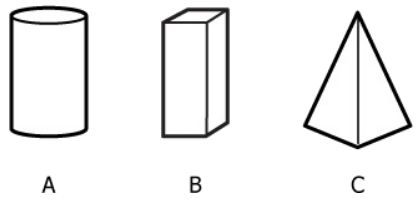

Which shape is a rectangular prism?

A. A

B. B

C. C

6.

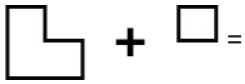

A. 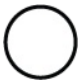

B. 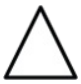

C. 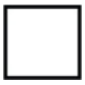

7.

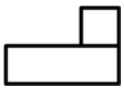

What 2 shapes make this shape?

A. rectangle and square

B. triangle and square

C. circle and square

8.

How many sides on a rectangle?

A. 4

B. 2

C. 3

9.

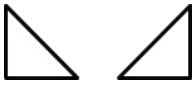

What shape can these triangles make?

A. 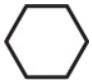

B. 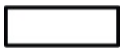

C. 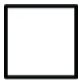

10.

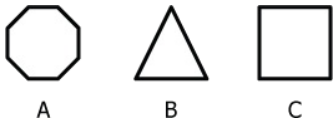

Which has the fewest sides?

A. A

B. B

C. C

11.

Which toy looks like a rectangle?

A. 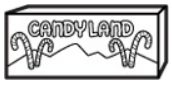

B. 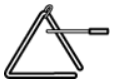

C. 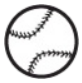

12.

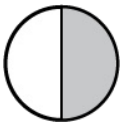

What fraction is shaded?

A. $\frac{1}{4}$

B. $\frac{1}{2}$

C. $\frac{1}{3}$

13.

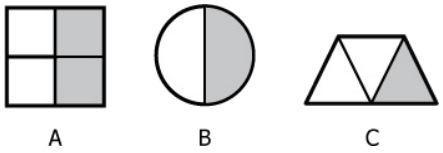

Which shape is $\frac{1}{3}$ shaded?

A. A

B. B

C. C

14.

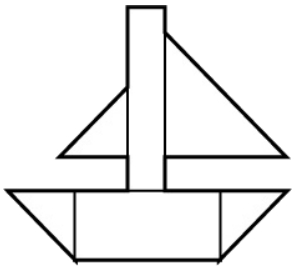

How many 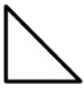 ?

A. 5

B. 2

C. 4

15.

Which are congruent?

A. 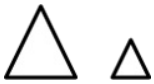

B. 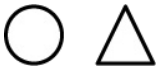

C. 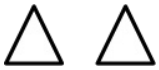

16.

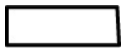

How many sides?

A. 5

B. 4

C. 2

© 2013 University of Oregon