**Math Geometry 1_5**

Student Name:_____ Date:_____

**1.**

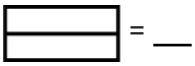

= ___

**A.** 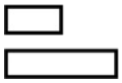

**B.** 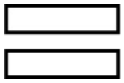

**C.** 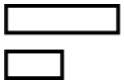

**2.**

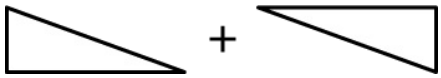

What shape do these make?

**A.** 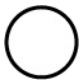

**B.** 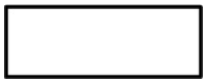

**C.** 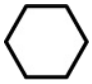

**3.**

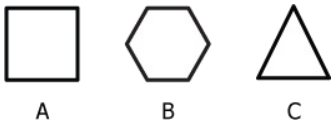


Which is a hexagon?

**A.** A

**B.** B

**C.** C

**4.**

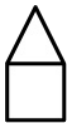

= ___

**A.** 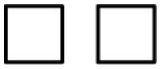

**B.** 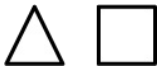

**C.** 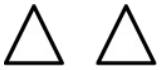

**5.**

Which are congruent?

**A.** 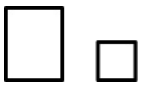

**B.** 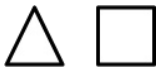

**C.** 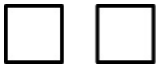

**6.**

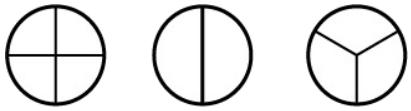

A B C

Which pie is cut in half?

**A.** A

**B.** B

**C.** C

**7.**

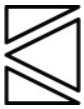

What shape can these triangles make?

**A.** 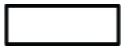

**B.** 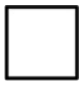

**C.** 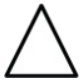

**8.**

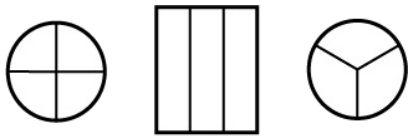

A B C

Which shape does NOT show thirds?

**A.** A

**B.** B

**C.** C

**9.**

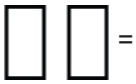

**A.** 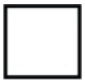

**B.** 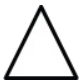

**C.** 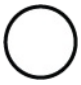

**10.**

How many sides on a triangle?

**A.** 3

**B.** 2

**C.** 4

**11.**

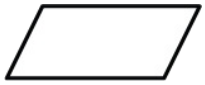

Which shapes make this one?

**A.** 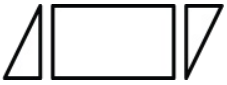

**B.** 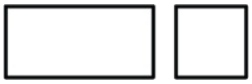

**C.** 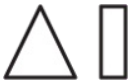

**12.**

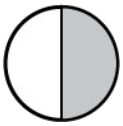

What fraction is shaded?

**A.** $\frac{1}{4}$

**B.** $\frac{1}{2}$

**C.** $\frac{1}{3}$

**13.**

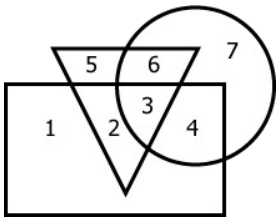


What number is in ◯ only?

**A.** 7

**B.** 2

**C.** 4

**14.**

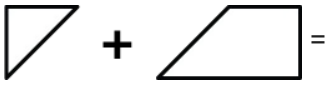

**A.** 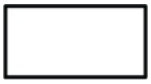

**B.** 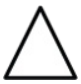

**C.** 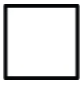

**15.**

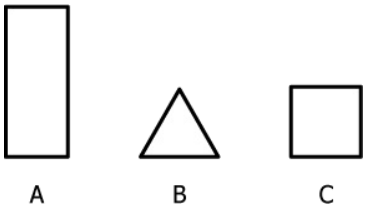


Which shape does NOT belong?

**A.** A

**B.** B

**C.** C

**16.**

Which make 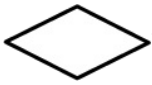 ?

**A.** 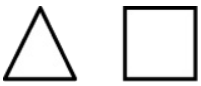

**B.** 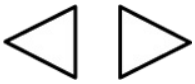

**C.** 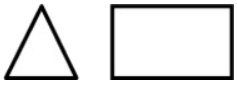

© 2013 University of Oregon