Math Geometry 1_3

Student Name:_____ Date:_____

1.

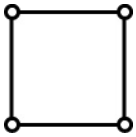

How many line segments make this shape?

A. 5

B. 4

C. 3

2.

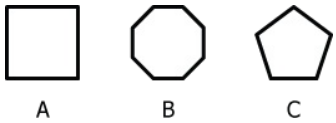

Which has the most sides?

A. A

B. B

C. C

3.

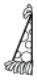

Which is the other half of this shape?

A. 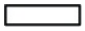

B. 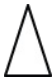

C. 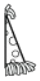

4.

Which are the same?

A. 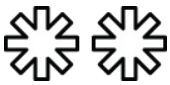

B. 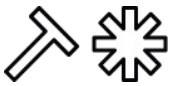

C. 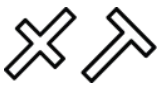

5.

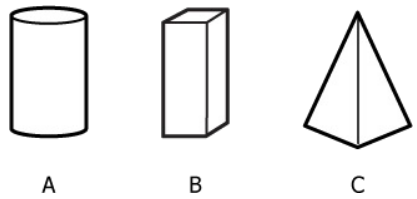

Which shape is a rectangular prism?

A. A

B. B

C. C

6.

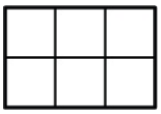

How many squares make the rectangle?

A. 5

B. 4

C. 6

7.

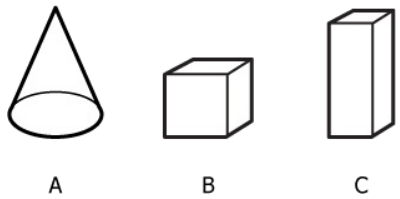

Which solid figure has a curved surface?

A. A

B. B

C. C

8.

Which toy looks like a square?

A. 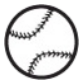

B. 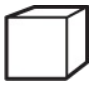

C. 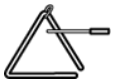

9.

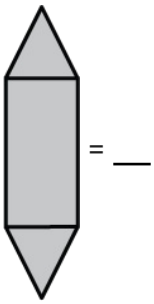

= ___

A. 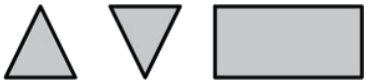

B. 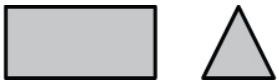

C. 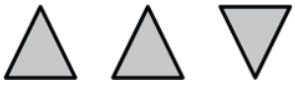

10.

Which are different?

A. 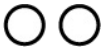

B. 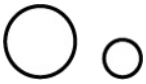

C. 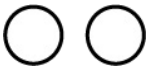

11.

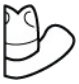

Which is missing?

A. 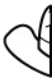

B. 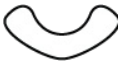

C. 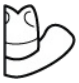

12.

Which are congruent?

A. 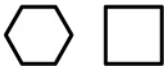

B. 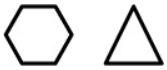

C. 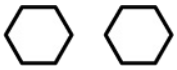

13.

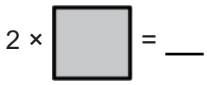

A. 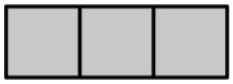

B. 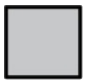

C. 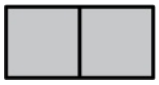

14.

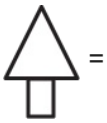

A. 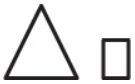

B. 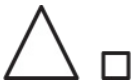

C. 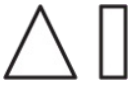

15.

How many times do you subtract 2 from 6 to get 0?

A. 3

B. 4

C. 6

16.

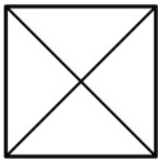

What shape do the triangles make?

A. octagon

B. pentagon

C. square

© 2013 University of Oregon