Math Measurement K_7

Student Name:_____ Date:_____

1.

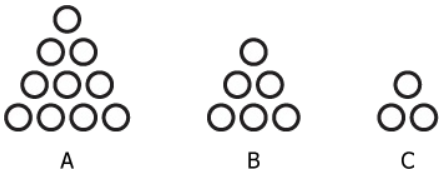

Which group has the most?

A. A

B. B

C. C

2.

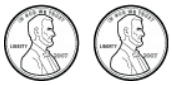

Count the money.

= ____¢

A. 2¢

B. 6¢

C. 4¢

3.

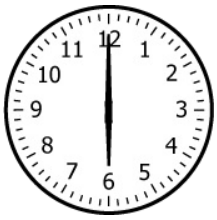

What time is it?

A. 5 O'Clock

B. 6 O'Clock

C. 7 O'Clock

4.

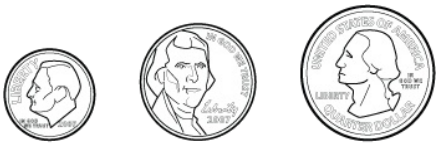

Which is worth the most?

A. 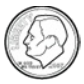

B. 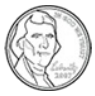

C. 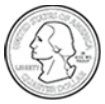

5.

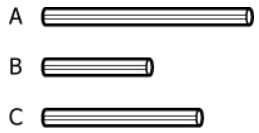

Put these straws in order from shortest to longest.

A. A, B, C

B. B, C, A

C. B, A, C

6.

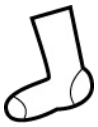

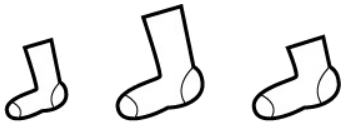

Which one is the same?

A B C

A. A

B. B

C. C

7.

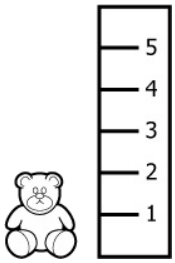

Measure Teddy.

How many units tall is Teddy?

A. 3 units

B. 4 units

C. 2 units

8.

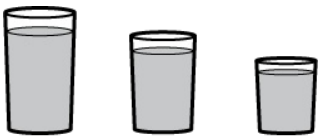

A B C

Which glass holds the most?

A. A

B. B

C. C

9.

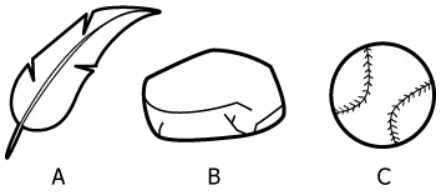

Which is heaviest?

A. A

B. B

C. C

10.

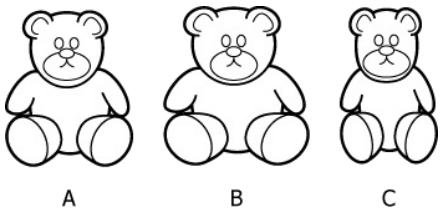

Which bear is the thinnest?

A. A

B. B

C. C

11.

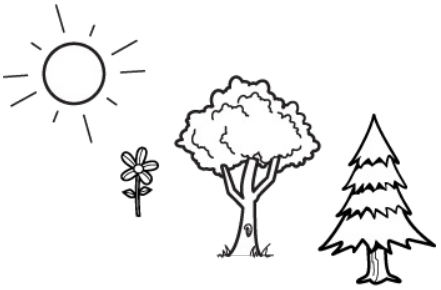

In this picture, which is closest to the sun?

A. 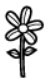

B. 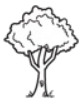

C. 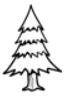

12.

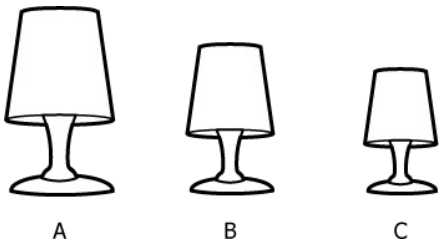

Which lamp is shortest?

A. A

B. B

C. C

13.

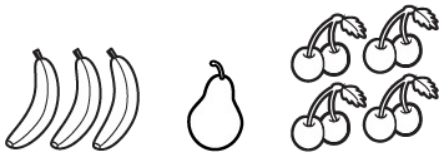

Which group has the most pieces of fruit?

A. 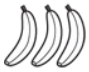

B. 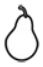

C. 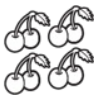

14.

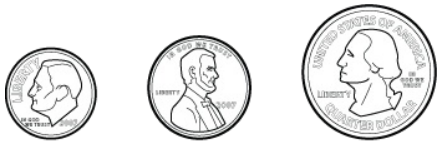

A B C

Which is a penny?

A. A

B. B

C. C

15.

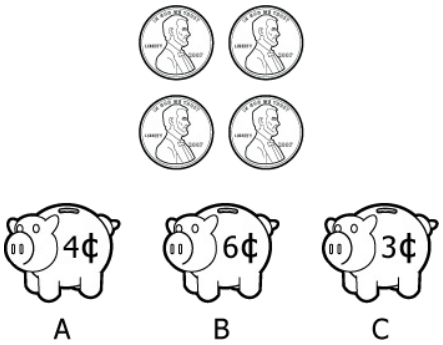

Which piggy bank does the money go in?

A. A

B. B

C. C

16.

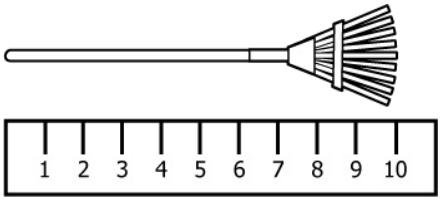

How long is the rake?

A. 10 units

B. 9 units

C. 8 units

© 2013 University of Oregon