Math Geometry K_7

Student Name:_____ Date:_____

1.

Which has 5 sides?

A. 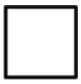

B. 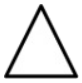

C. 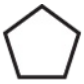

2.

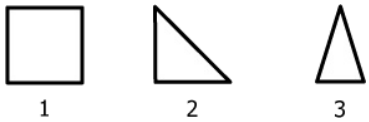

Which is a square?

A. 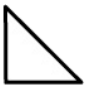

B. 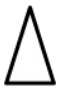

C. 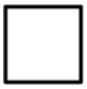

3.

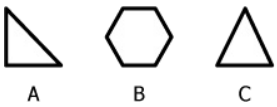

Which is different?

A. A

B. B

C. C

4.

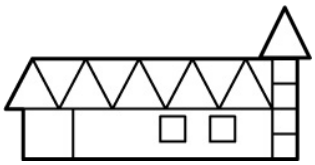

How many circles?

A. 0

B. 7

C. 1

5.

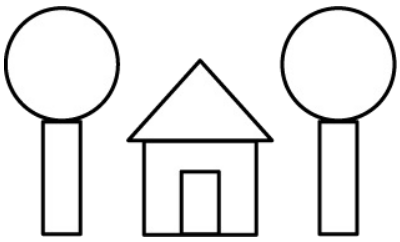

How many rectangles?

A. 2

B. 4

C. 6

6.

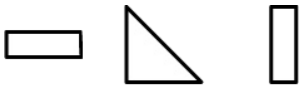

Which is not like the others?

A. 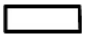

B. 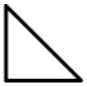

C. 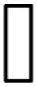

7.

Which has 3 equal sides?

A. 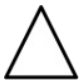

B. 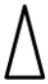

C. 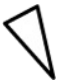

8.

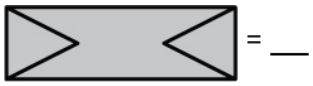

A. 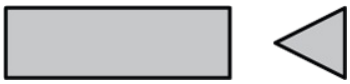

B. 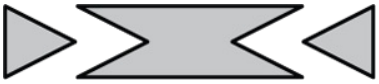

C. 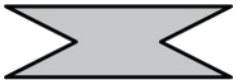

9.

Which has 6 equal sides?

A. 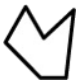

B. 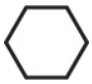

C. 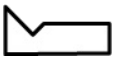

10.

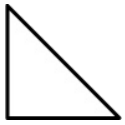

How many sides?

A. 3

B. 2

C. 4

11.

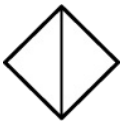

What 2 shapes make this shape?

A. squares

B. circles

C. triangles

12.

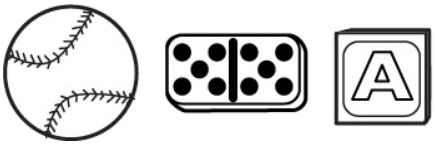

ball, domino, block

Which has 2 long sides and 2 short sides?

A. ball

B. domino

C. block

13.

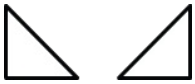

What shape can these triangles make?

A. 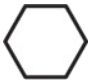

B. 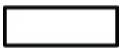

C. 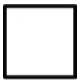

14.

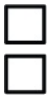

What shape can these squares make?

A. 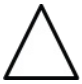

B. 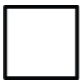

C. 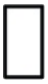

15.

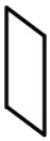

Which shapes make this one?

A. 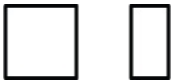

B. 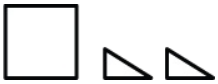

C. 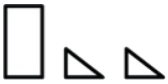

16.

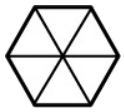

How many triangles?

A. 7

B. 5

C. 6

© 2013 University of Oregon