Math Geometry K_2

Student Name:_____ Date:_____

1.

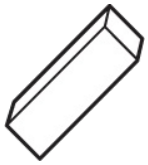

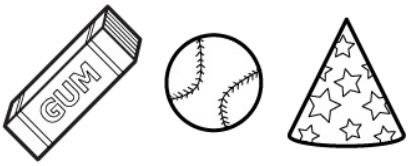

Which is the same shape?

A. A

B. B

C. C

2.

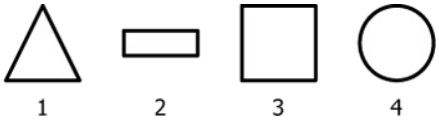

Which is a triangle?

A. 4

B. 3

C. 1

3.

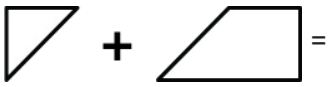

A. 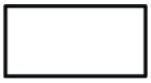

B. 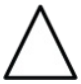

C. 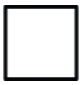

4.

Which toy looks like a square?

A. 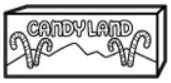

B. 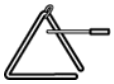

C. 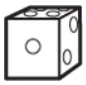

5.

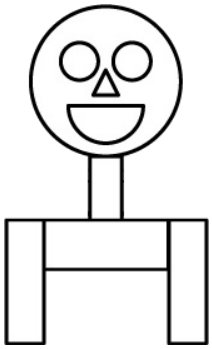

The neck is a ___.

A. square

B. rectangle

C. triangle

6.

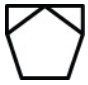

Which shapes make this one?

A. 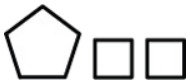

B. 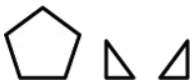

C. 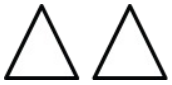

7.

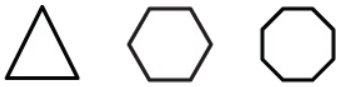

Which has 8 sides?

A. 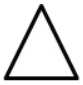

B. 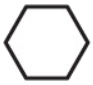

C. 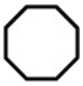

8.

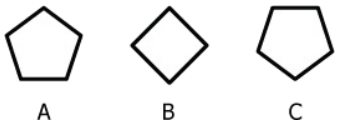

Which are pentagons?

A. A and B

B. B and C

C. A and C

9.

Which is a square?

A. 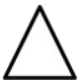

B. 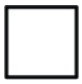

C. 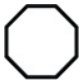

10.

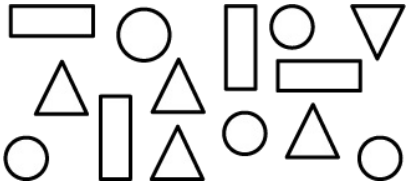

How many 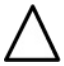 ?

A. 6

B. 5

C. 7

11.

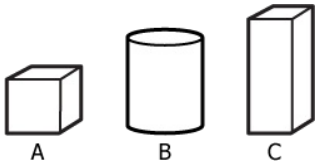

Which is different?

A. A

B. B

C. C

12.

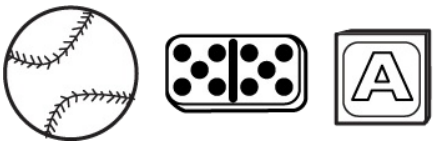

ball, domino, block

Which has 2 long sides and 2 short sides?

A. ball

B. domino

C. block

13.

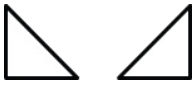

What shape can these triangles make?

A. 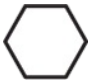

B. 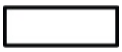

C. 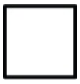

14.

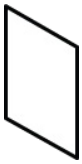

Which shapes make this one?

A. 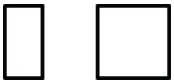

B. 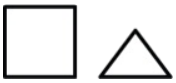

C. 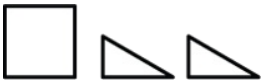

15.

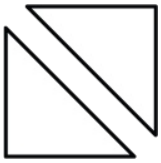

What shape can the triangles make?

A. square

B. hexagon

C. pentagon

16.

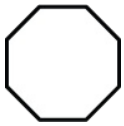

How many sides?

A. 1

B. 6

C. 8

© 2013 University of Oregon