Math Numbers and Operations K_4

Student Name:_____ Date:_____

1.

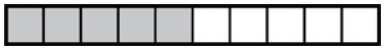

How many gray boxes?

A. 6

B. 5

C. 2

2.

1, 2, 3, 4, 5

What number is first?

A. 5

B. 2

C. 1

3.

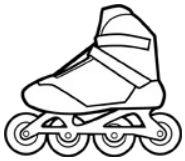

How many wheels?

A. 3

B. 4

C. 5

4.

9		11

What number is missing?

A. 9

B. 10

C. 12

5.

3 5 7

Which number has a value in between the other two?

A. 3

B. 7

C. 5

6.

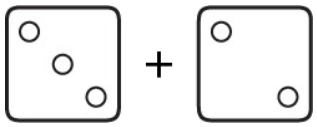

How many?

A. 6

B. 4

C. 5

7.

8, 7, 6, __

What number goes here?

A. 10

B. 4

C. 5

8.

△△ + △△△ = __

A. 9

B. 5

C. 6

9.

□○○_○○□○○

What goes here?

A. □

B. △

C. ○

10.

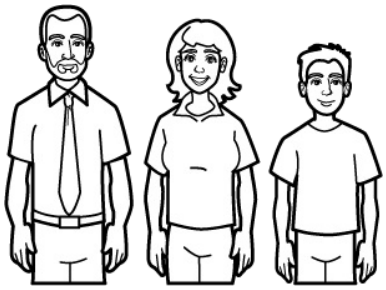

Who is last?

A. 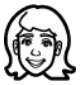

B. 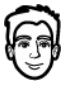

C. 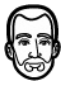

11.

☆☆☆☆☆ ☆☆☆☆☆

How many?

A. 11

B. 10

C. 8

12.

18		20

What number is missing?

A. 21

B. 19

C. 17

13.

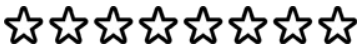

Take 3 away.

How many are left?

A. 8

B. 3

C. 5

14.

3 5 7

Which has the least value?

A. 5

B. 7

C. 3

15.

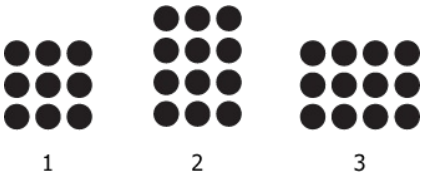

Which show the same number?

A. 1 and 3

B. 1 and 2

C. 2 and 3

16.

Which shows 8?

A. 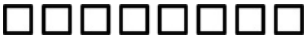

B. 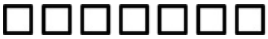

C. 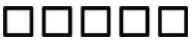

© 2013 University of Oregon